Name_____

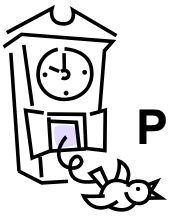

Passage of Time (half hour)

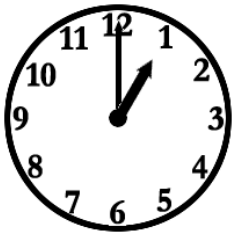

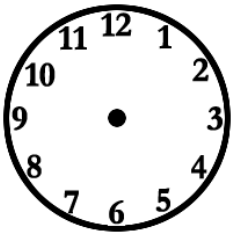

Draw the clock hands to show the passage of time.

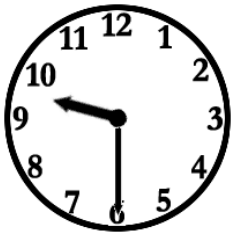

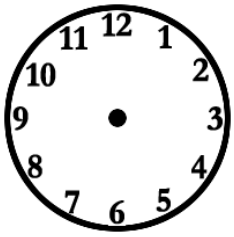

What time will it be in 2 hours
30 minutes?

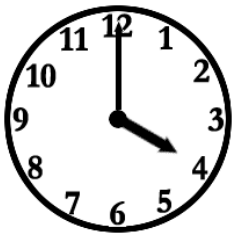

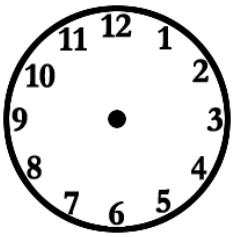

What time will it be in 1 hour
30 minutes?

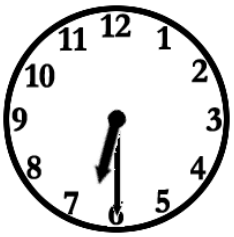

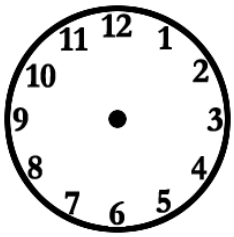

What time will it be in 4 hours
30 minutes?

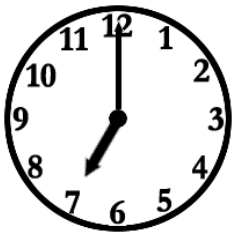

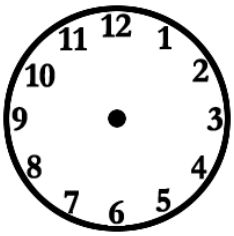

What time will it be in 2 hours
30 minutes?

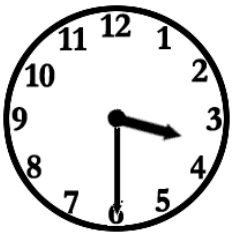

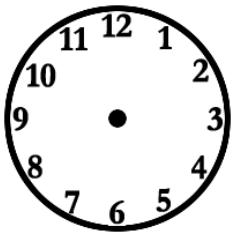

What time will it be in 5 hours
30 minutes?

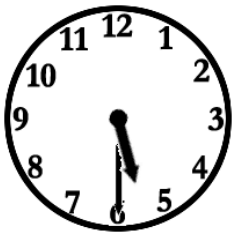

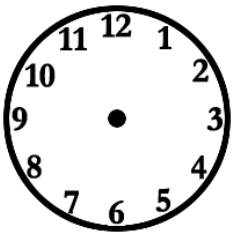

What time will it be in 2 hours
0 minutes?

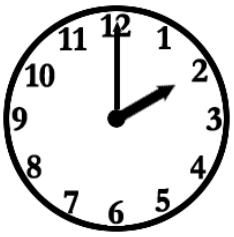

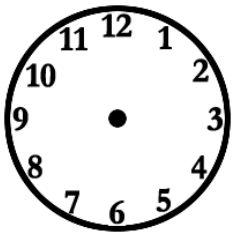

What time will it be in 4 hours
30 minutes?

What time will it be in 10 hours
30 minutes?

© Damand Promotions
www.Damand.com